Copyright © Kendall Hunt Publishing Company

Name _____ Date _____

Homework

Fill in each column so that each fraction is shown four different ways.

	Common Fraction	Decimal Fraction	Drawing	Number Line
1.		0.1	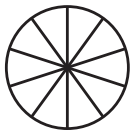	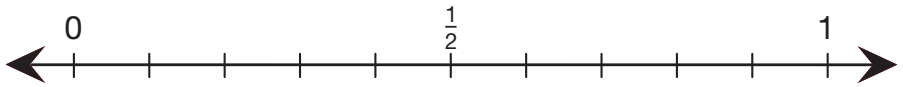
2.	$\frac{2}{10}$		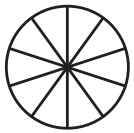	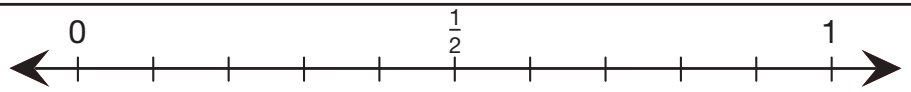
3.			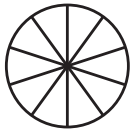	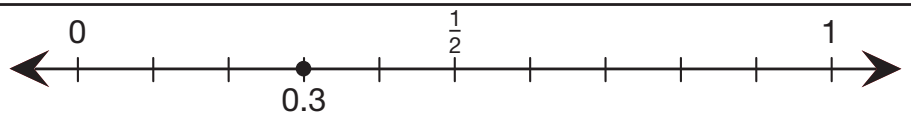
4.			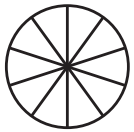	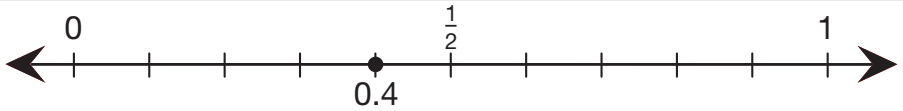
5.		0.5	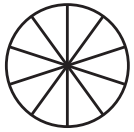	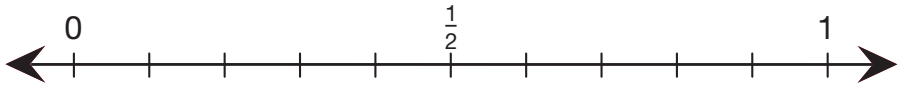

Name _____ Date _____

	Common Fraction	Decimal Fraction	Drawing	Number Line
6.	$\frac{6}{10}$		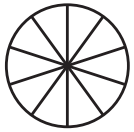	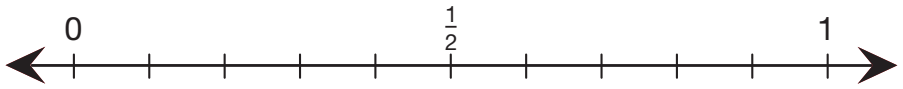
7.			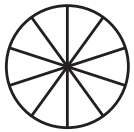	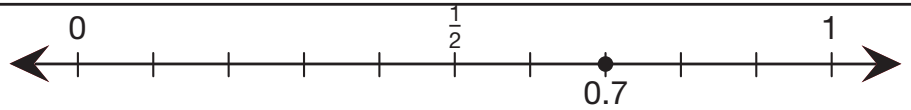
8.			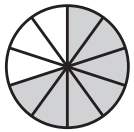	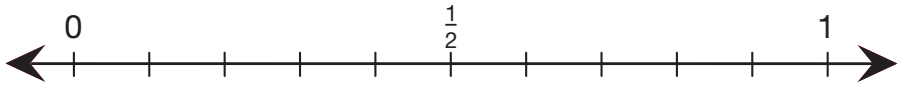
9.	$\frac{9}{10}$		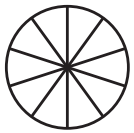	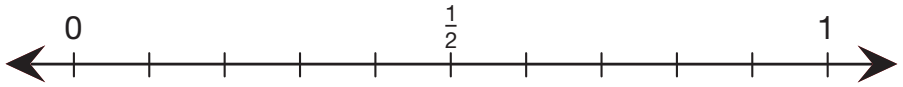
10.		1.0	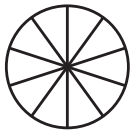	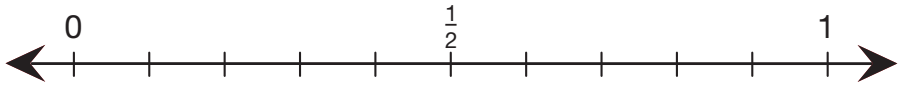

Copyright © Kendall Hunt Publishing Company