Copyright © Kendall Hunt Publishing Company

Name _____ Date _____

Homework

Fill in each column so that each fraction is shown four different ways.

	Common Fraction	Decimal Fraction	Drawing	Number Line
1.		0.1	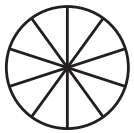	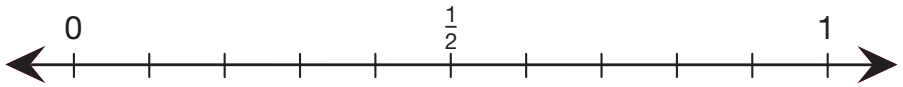
2.	$\frac{2}{10}$		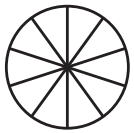	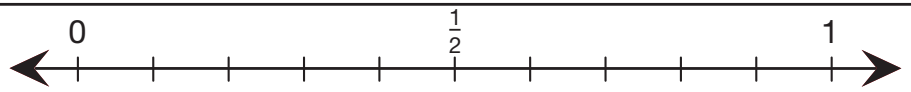
3.			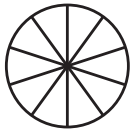	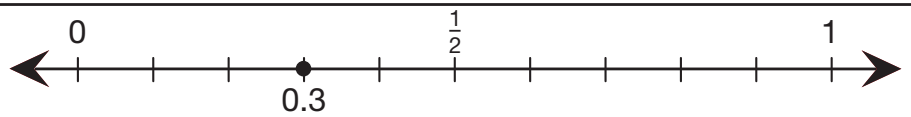
4.			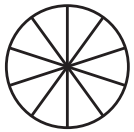	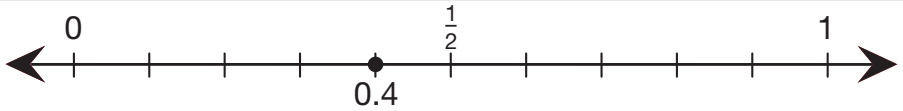
5.		0.5	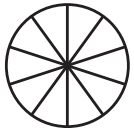	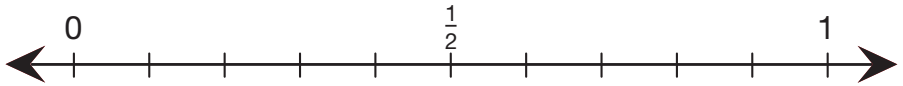