Name _____ Date _____

Showing Fractions and Decimals

N

Show the fraction in five other ways.

_____
decimal

$\frac{25}{100} = \frac{1}{4}$
_____
fraction

_____
decimal words

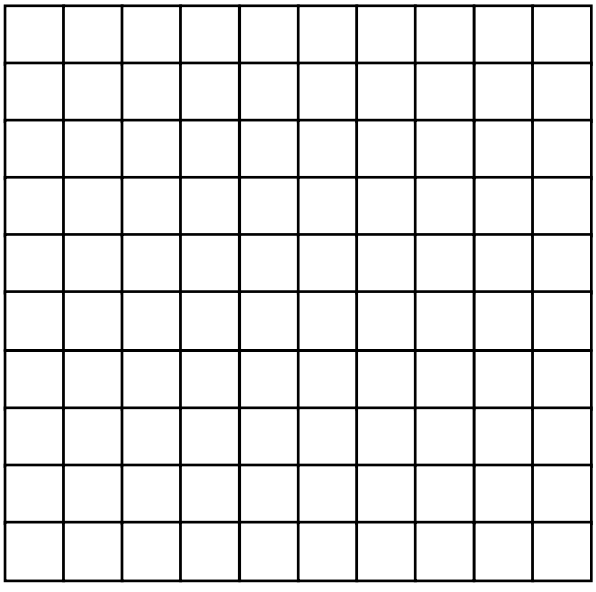

Shade $\frac{25}{100}$ of the square.

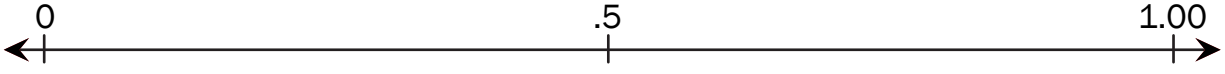

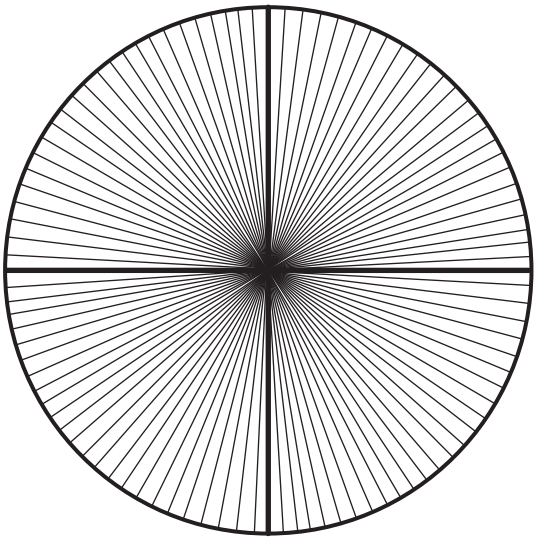

The red circle is one whole.

Copyright © Kendall Hunt Publishing Company