Name _____ Date _____

L Add to the Pattern

Circle A

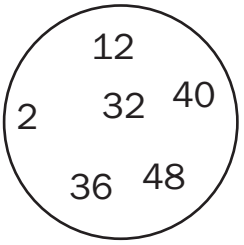

Circle B

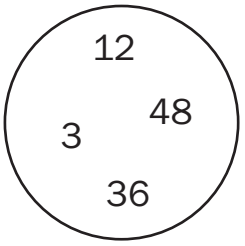

Circle C

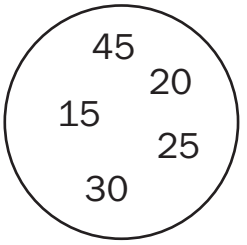

Look at the numbers in each of the circles above and use them to answer the following questions.

1. A. What do the numbers in Circle A have in common? Write a rule to explain your thinking.

   B. What do the numbers in Circle B have in common? Write a rule to explain your thinking.

   C. What do the numbers in Circle C have in common? Write a rule to explain your thinking.

2. Use your rules to add two more numbers to each circle.

3. Find a number that could belong in all three circles.

Copyright © Kendall Hunt Publishing Company