Name _____ Date _____

Represent Fractions

Show the given numbers with circles, rectangles, and number lines.

For circles, one circle is the unit whole: 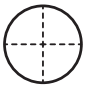

For rectangles, this size rectangle is the unit whole: 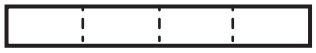

For number lines, the segment from 0 to 1 is the unit whole: 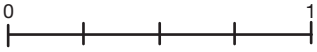

Number	Representation
Example $1\frac{3}{4}$	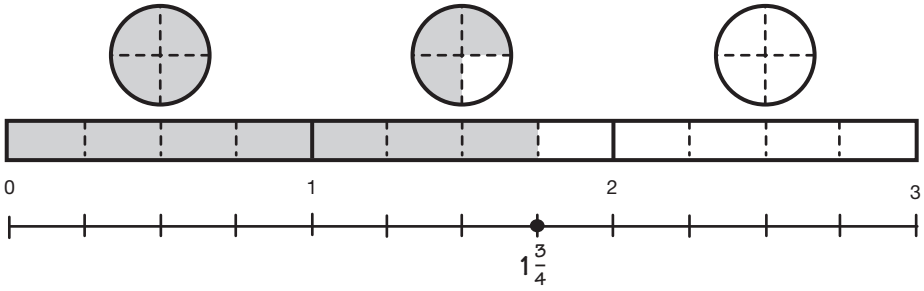
A. $\frac{1}{4}$	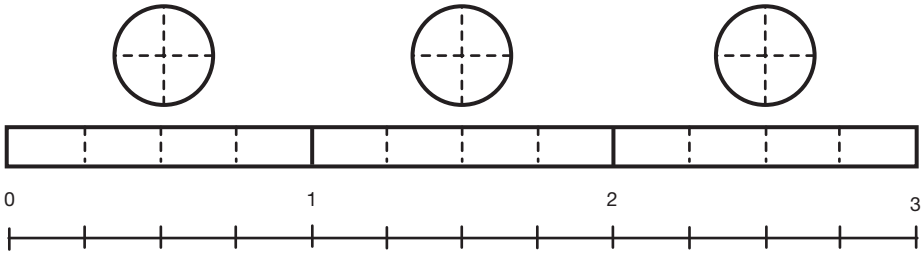
B. $\frac{5}{4}$	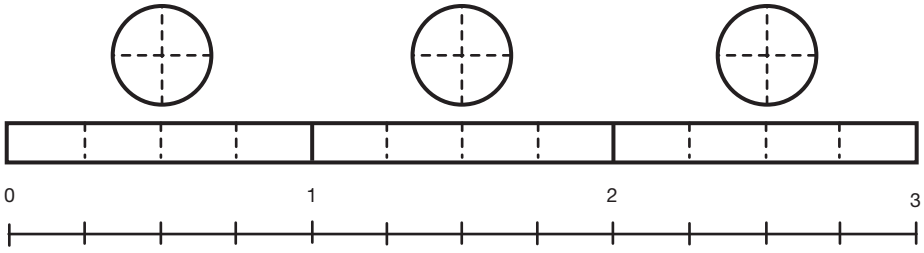
C. $2\frac{1}{2}$	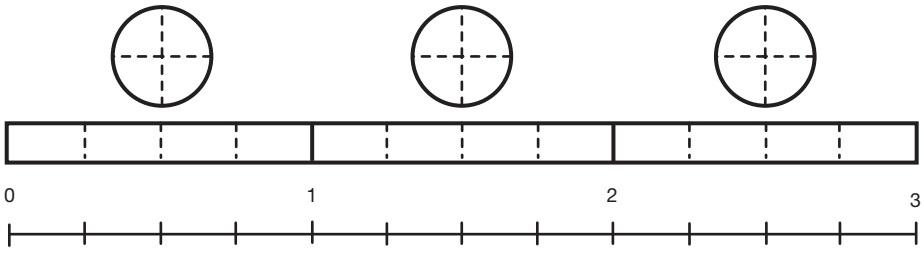

Copyright © Kendall Hunt Publishing Company