Name _____ Date _____

CC Fraction Fill

N

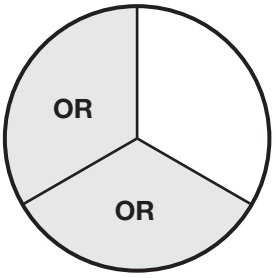

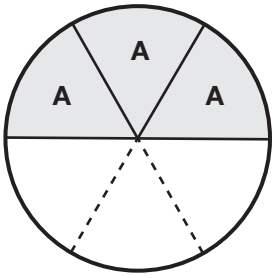

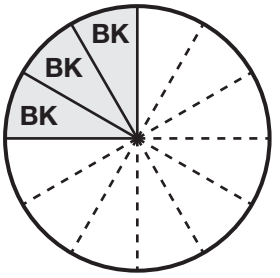

Two teams are playing Fraction Fill 2. The Game Board looks like this for Team 1's next turn.

1. Team 1 spins a 1. What is their best move? Draw how you would add the pieces. Use fraction circle pieces to help you.

2. Write number sentences for any completed circles.

Copyright © Kendall Hunt Publishing Company