Name _____ Date _____

J Finding Fractions

N

1.

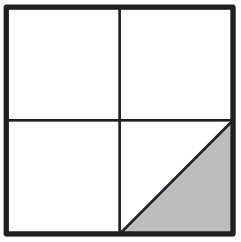

What fraction of the large square is shaded?

2.

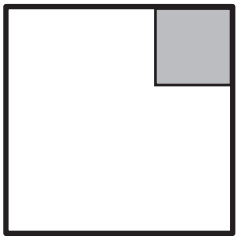

What fraction of the large square is shaded?

3.

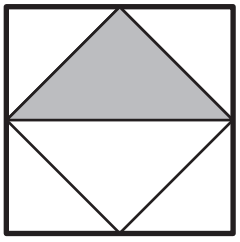

What fraction of the large square is shaded?

4.

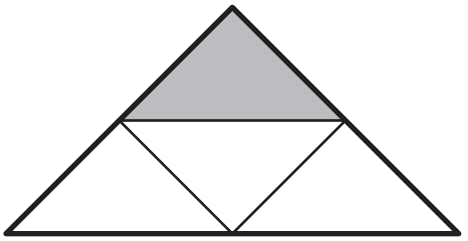

What fraction of the large triangle is shaded?

5. Explain your reasoning for Question 3.

Copyright © Kendall Hunt Publishing Company