Name _____ Date _____

Part 5 Representing Fractions

Show the given numbers with circles or rectangles and number lines.

For circles, one circle is the unit whole: 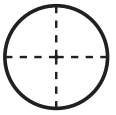

For rectangles, this size rectangle is the unit whole: 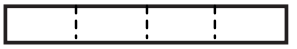

For number lines, the segment from 0 to 1 is the unit whole: 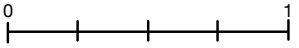

Number	Representation
Example $1\frac{3}{4}$	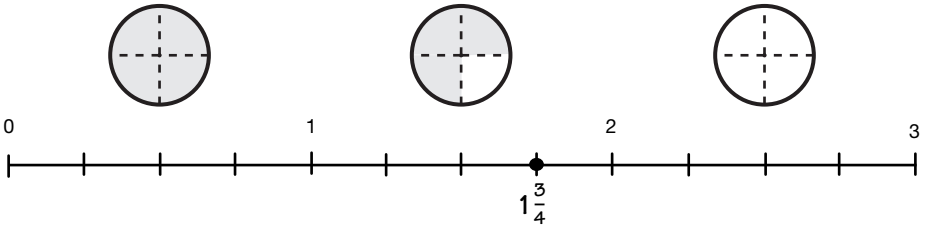
A. $\frac{7}{4}$	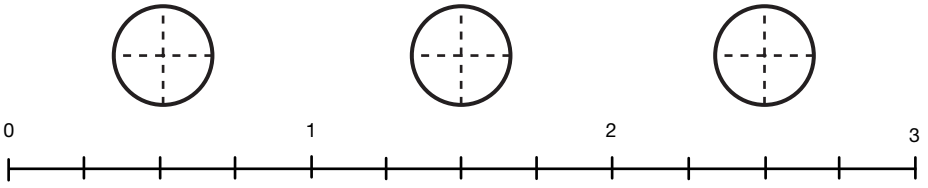
B. $1\frac{4}{6}$	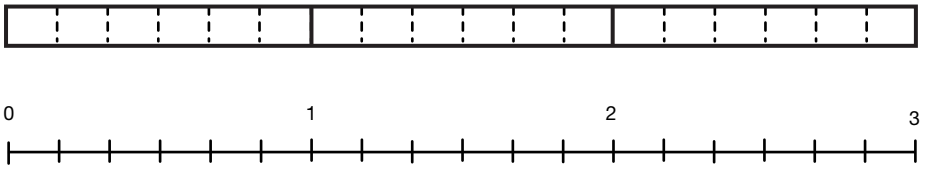
C. $2\frac{3}{5}$	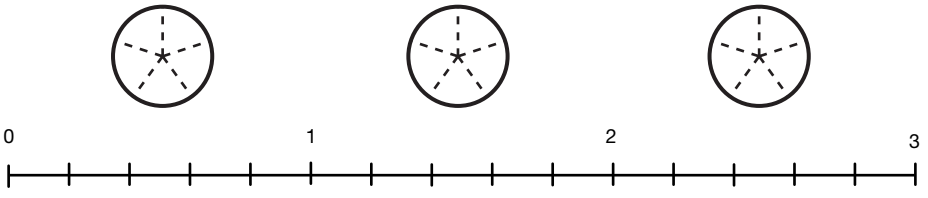
D. $\frac{4}{3}$	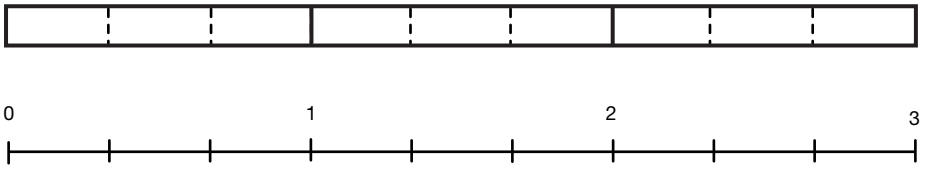

Copyright © Kendall Hunt Publishing Company