Name _____ Date _____

**B.** Look at Grace's game board. Explain how Grace found her solution.

Grace's Board

| | 5 | 10 | 13 |
|---|---|---|---|
| | ~~6~~ | ~~1~~ | ~~3~~ |
| − | 4 | 8 | 5 |
| | 1 | 2 | 8 |

**C.** Who found the largest difference, Jessie or Grace?

**4.** Jerome and Maya played a game for the smallest difference. Finish the solutions started by Jerome and Maya. Then use an estimation strategy to decide if your answers are reasonable. Circle the winner.

Jerome

| | | 10 | | |
|---|---|---|---|---|
| | 1 | ~~5~~ | ~~0~~ | 8 |
| − | | 3 | 9 | 2 |
| | | | | 6 |

Estimation Strategy

Maya

| | | | | |
|---|---|---|---|---|
| | 1 | 0 | 2 | 3 |
| − | | 9 | 8 | 5 |

Estimation Strategy

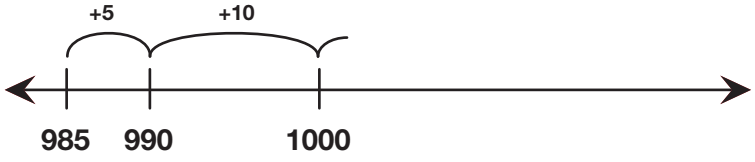


1023 − 985 =

Copyright © Kendall Hunt Publishing Company