Name _____ Date _____

Strategies to Find Area

1.

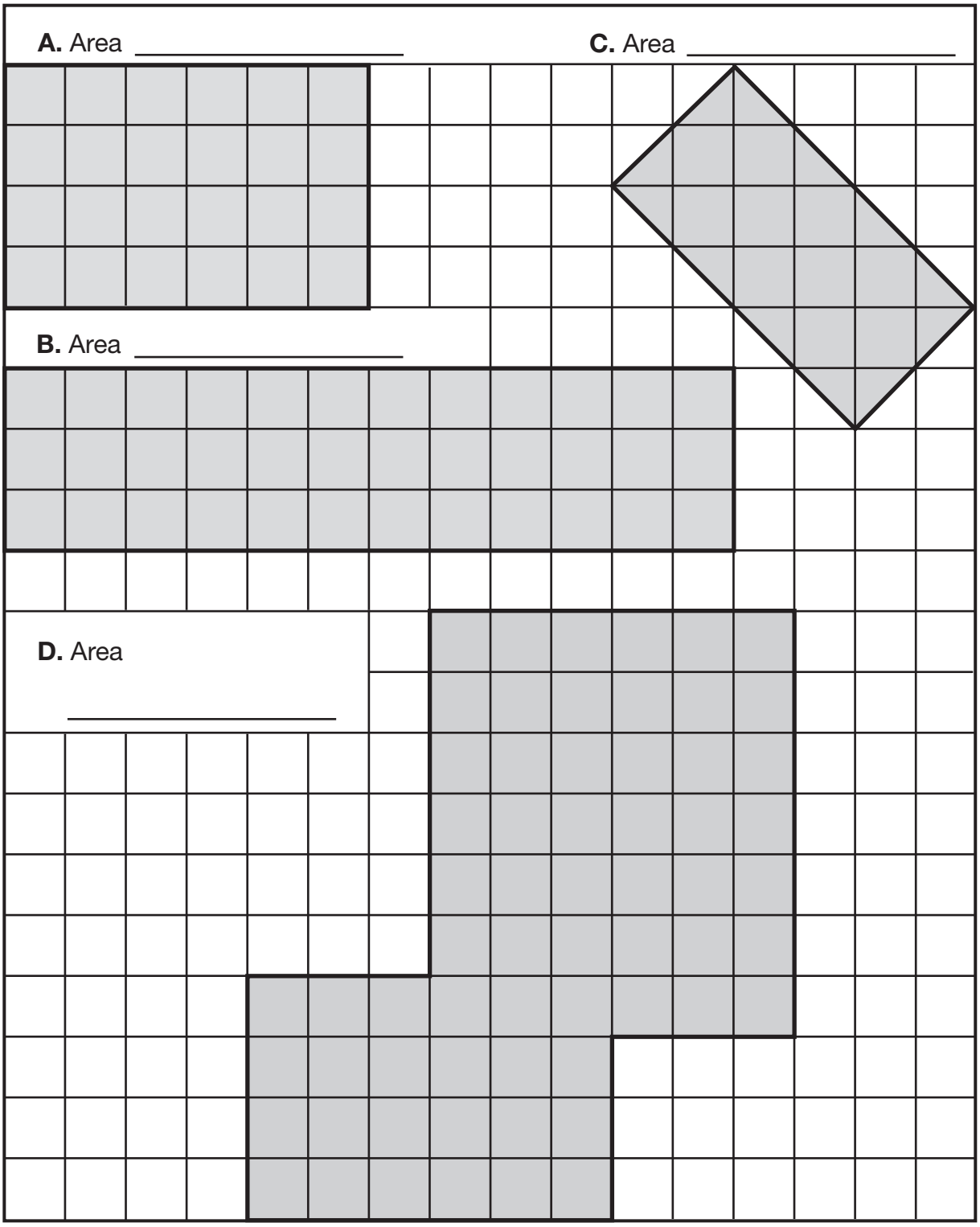

Use two methods to find the area of each shape. Share your strategies. The area of each small square is 1 square centimeter.

A. Area _____

B. Area _____

C. Area _____

D. Area _____

Copyright © Kendall Hunt Publishing Company