Name _____ Date _____

2. Find the area of each shaded shape. You can use a ruler when needed. Write a number sentence that shows what you did to find the area.

A.

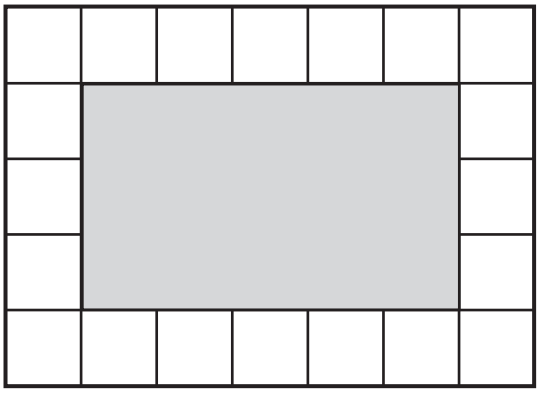

Area _____

B.

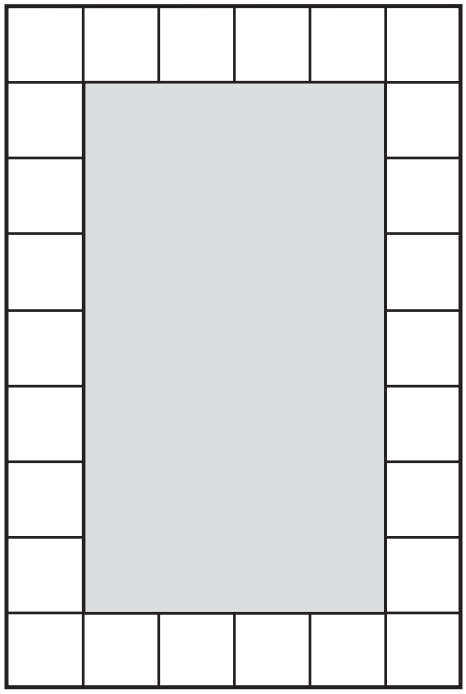

Area _____

C.

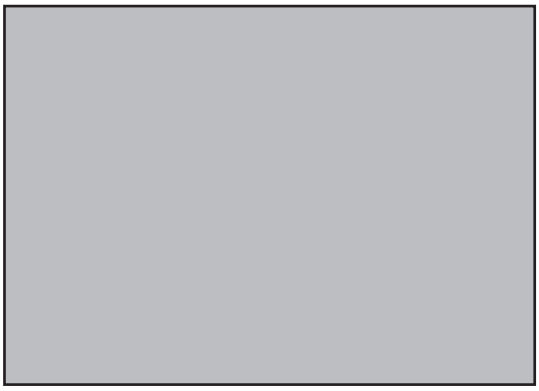

Area _____

D.

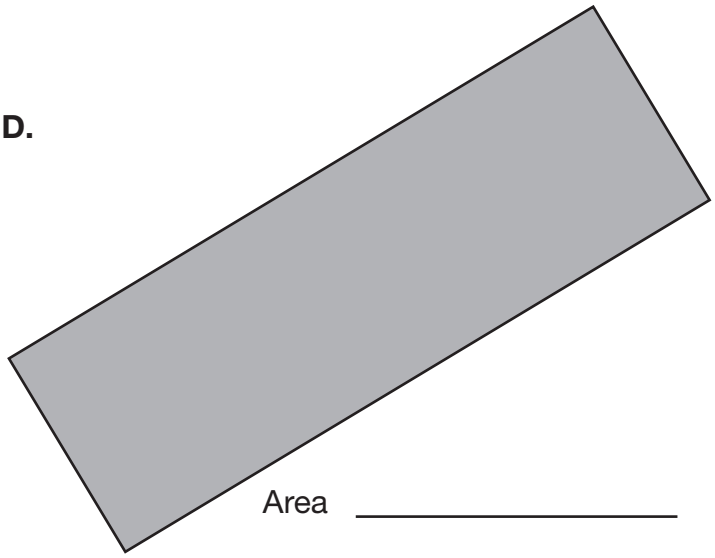

Area _____

E.

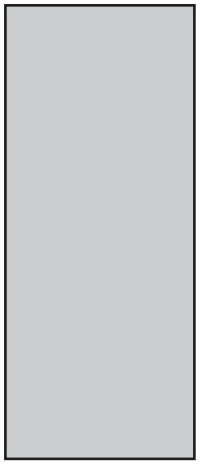

Area _____

Copyright © Kendall Hunt Publishing Company