Name _____ Date _____

Multiply to Find Volume

Homework

1. Find the volume to complete the table. Include labels.

	Height	Width	Length	Volume
A.	15 ft.	5 ft.	30 ft.	
B.	24 cm	15 cm	5 cm	
C.	39 m	12 m	9 m	
D.	200 in.	500 in.	50 in.	
E.	42 yd.	8 yd.	21 yd.	
F.	25 m	10 m	40 m	

2.

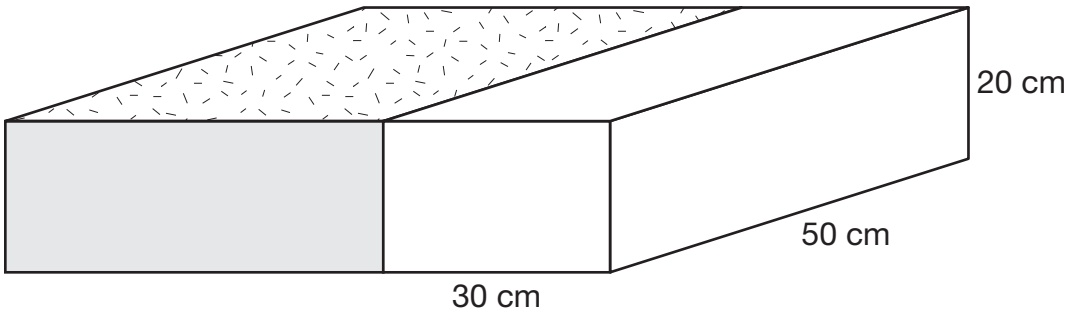

The shape in the sketch is built from two smaller boxes. The shape has a volume of 80,000 cm^3.

Find the volume of the shaded box.

Volume _____

Copyright © Kendall Hunt Publishing Company

Name _____ Date _____

3.

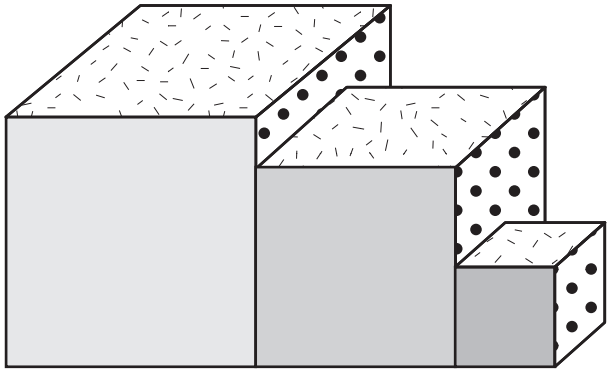

The figure is built from three cubes. Find the volume of the entire figure. Show your work and include unit.

Volume _____

4.

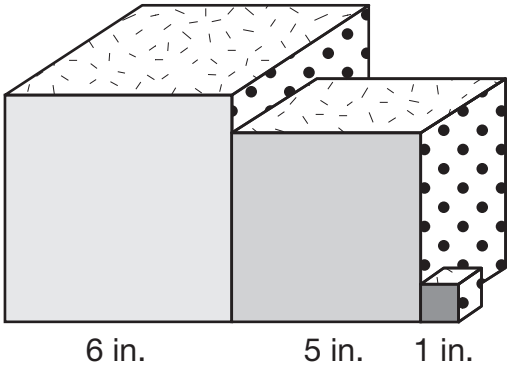

Another figure is built from three cubes. Find the volume of the entire figure. Show your work and include units.

Volume _____

5. Look at the shapes in Questions 3 and 4. Which shape will hold more water? Explain your thinking.

Copyright © Kendall Hunt Publishing Company