Name _____ Date _____

Represent Decimals

Homework

Fill in the missing information. The first one is done as an example.

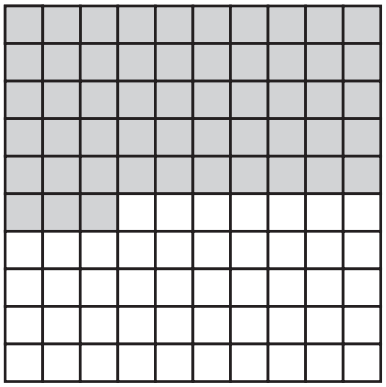

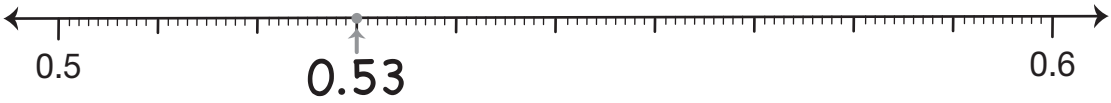

Example:

0.53
decimal

$\frac{53}{100}$
fraction

fifty-three hundredths
words

.5 + .03
expanded form

1.

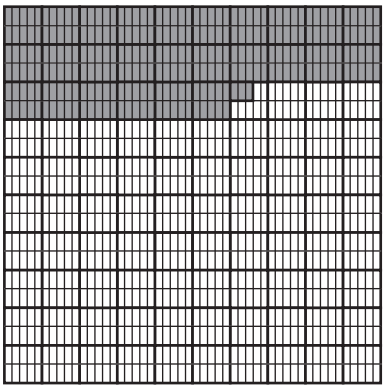

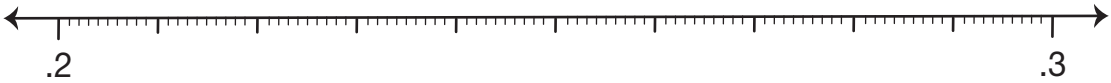

_____
decimal

$\frac{263}{1000}$
fraction

_____
words

_____
expanded form

Copyright © Kendall Hunt Publishing Company

Name _____ Date _____

2.

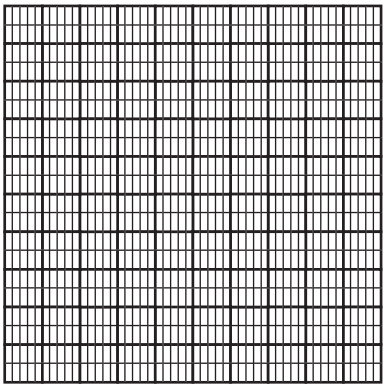

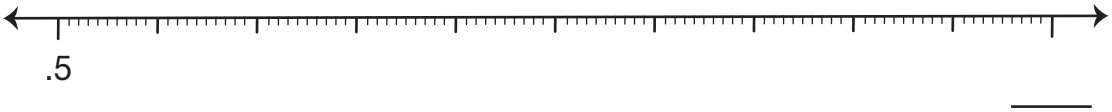

0.573
decimal

_____
fraction

_____
words

_____
expanded form

_____

3.

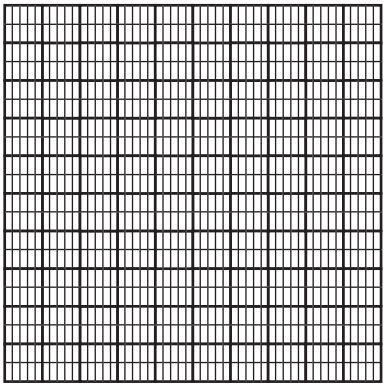

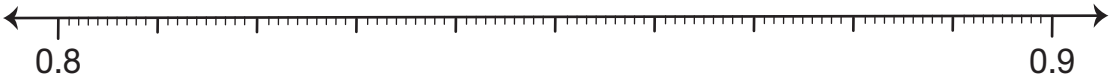

_____
decimal

_____
fraction

_____
words

0.8 + .007
expanded form

Copyright © Kendall Hunt Publishing Company

Name _____ Date _____

4.

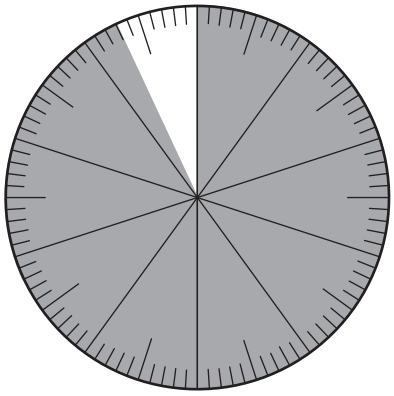

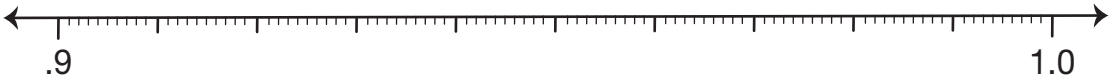

_____ decimal

_____ fraction

_____ words

_____ expanded form

5.

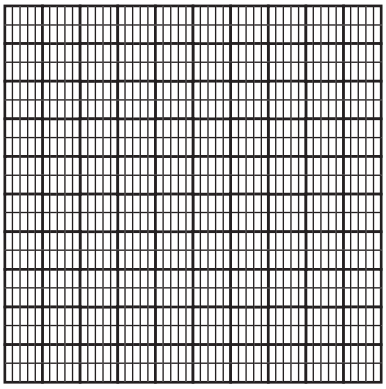

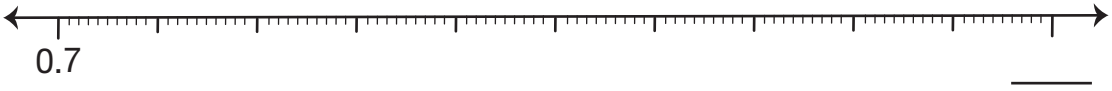

_____ decimal

_____ fraction

seven hundred twenty-four thousandths
words

_____ expanded form

_____

Copyright © Kendall Hunt Publishing Company

Name _____ Date _____

6.

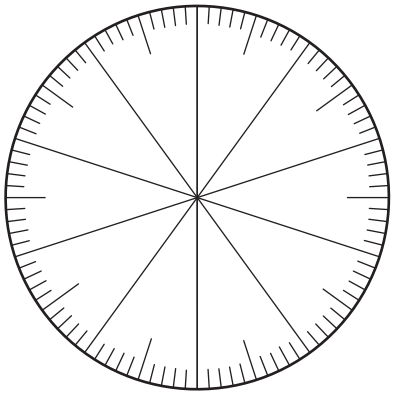

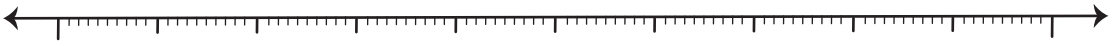

.06
decimal

_____
fraction

_____
words

_____
expanded form

_____ _____

7.

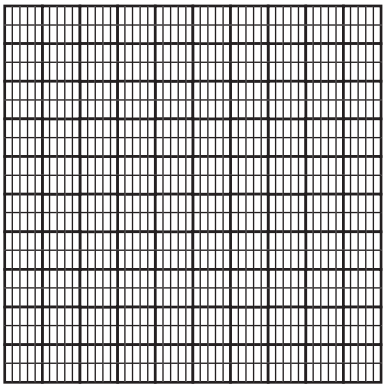

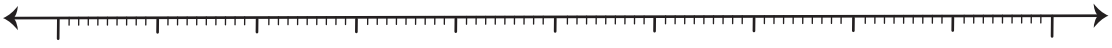

.065
decimal

_____
fraction

_____
words

_____
expanded form

_____ _____

Copyright © Kendall Hunt Publishing Company