Teacher Guide

Add and Subtract Decimals Quiz (TG pp. 1–2) Questions 1–3

1. Solution strategies will vary.

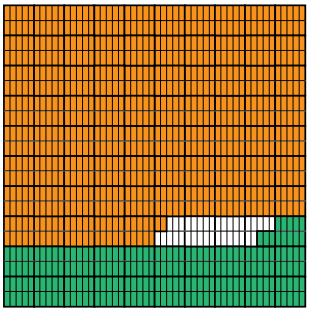

   A. Using a grid:

   Number sentence .752 + .213 = .965

   B. Using expanded form to solve 6.46 – 5.51:

$$\begin{array}{r} 6.49 = 6 + 0.4 + 0.09 = 5 + 1.4 + 0.09 \\ \underline{5.51 = 5 + 0.5 + 0.01 = 5 + 0.5 + 0.01} \\ 0 + \ \ .9 + 0.08 = .98 \end{array}$$

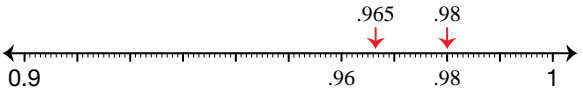

   C. 0.98;

2. Solution strategies will vary.

   A. Using compact method:

$$\begin{array}{r} 7\ 16 \\ 2.\cancel{8}\cancel{6} \\ -\ 1.79 \\ \hline 1.07 \end{array}$$

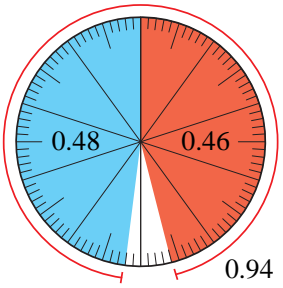

   B. Using hundredths circle:

   C. Representations will vary. Using base-ten shorthand:

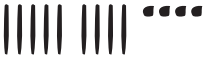

   D. Mark's; Possible response: I know .94 is closer to 1 than 1.07 because 1.07 is .07 more than 1 and .94 is .06 less than 1.

3. Frank is incorrect. Possible response: If I just look at the tenths, 0.9 − 0.8 = 0.1, not 1.0.

Name _____ Date _____

Add and Subtract Decimals Quiz

1. Shannon and Roberto played the *Add or Subtract to 1 Game.*

A. Shannon made this problem:
.752 + .213
Show how to find Shannon's sum:

B. Roberto made this problem:
6.49 − 5.51
Show how to find Roberto's difference:

Number sentence _____

Number sentence _____

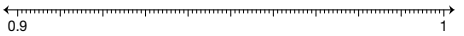

C. Place both answers on the number line below.

Which number is closer to 1? _____

Copyright © Kendall Hunt Publishing Company

Assessment Master TG • Grade 5 • Unit 8 • Lesson 8 1

Teacher Guide - Page 1

Name _____ Date _____

2. Jessie and Mark played the game, too.

A. Jessie made this problem:
2.86 − 1.79
Show how to find Jessie's difference:

B. Mark made this problem:
0.48 + 0.46
Show how to find Mark's sum:

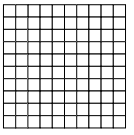

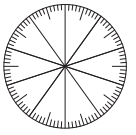

C. Represent Mark's answer using a hundredths grid, hundredths circle, or base-ten shorthand. The flat is the unit whole. Choose one way.

D. Which number is closer to 1, Jessie's or Mark's ? _____
How do you know?

3. Frank made this problem:

$$\begin{array}{r} .911 \\ -\ .809 \end{array}$$

He estimated the difference to be about 1. Do you agree or disagree? Explain why.

Copyright © Kendall Hunt Publishing Company

2 TG • Grade 5 • Unit 8 • Lesson 8 Assessment Master

Teacher Guide - Page 2

Copyright © Kendall Hunt Publishing Company